READ MEASURING TOOLS

KS1 – 2002 Paper

1.

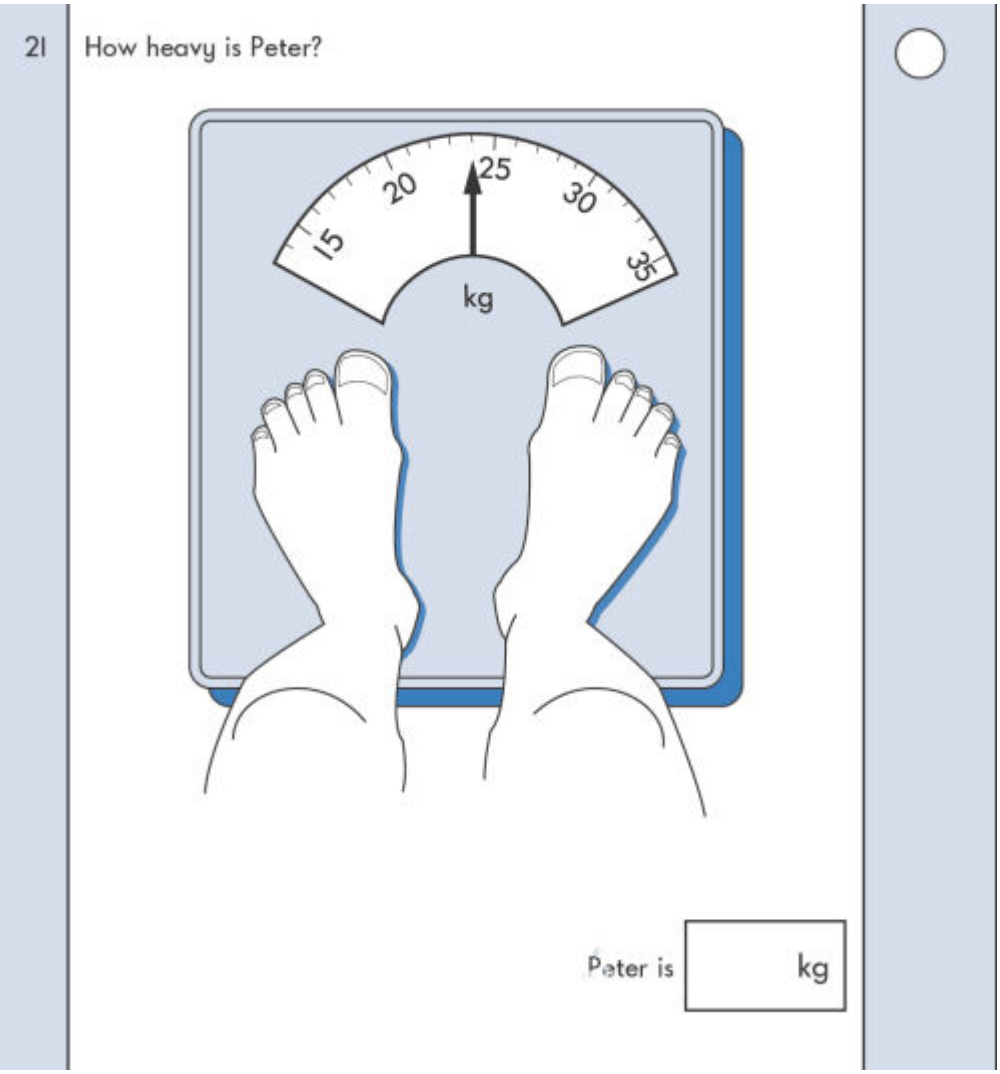

KS1 – 2005 Paper 2

2.

23

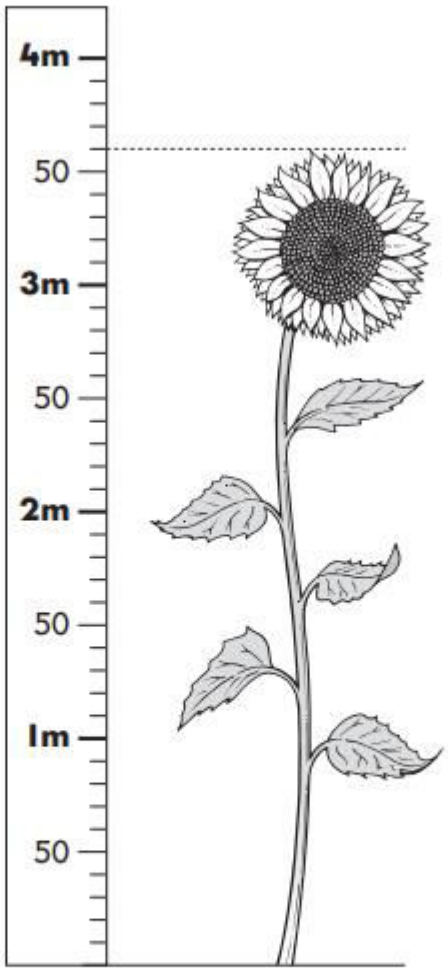

How tall is the sunflower?

m cm

KS1 – 2007 Paper 1

3.

22

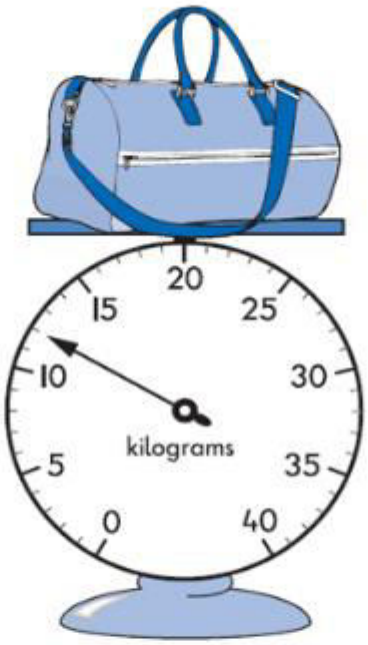

How much does the bag weigh?

kilograms

KS1 – 2009 Paper 2

4.

8 Ravi has a kitten.

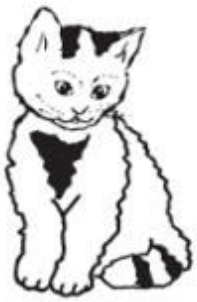

The scale shows the weight of the kitten.

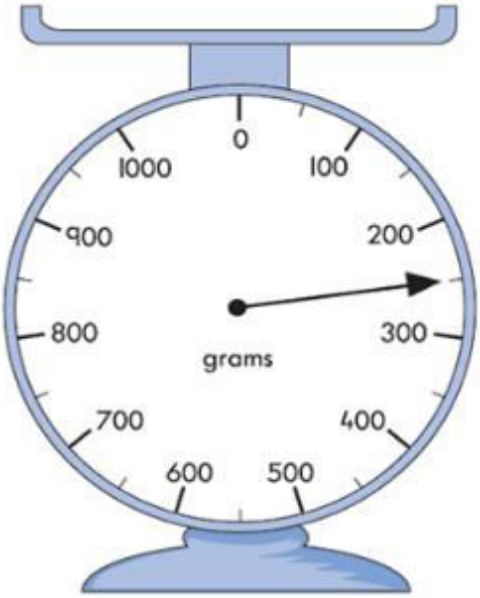

How much does the kitten weigh? grams

KS1 – 2016 Paper – Reasoning (Second)

5.

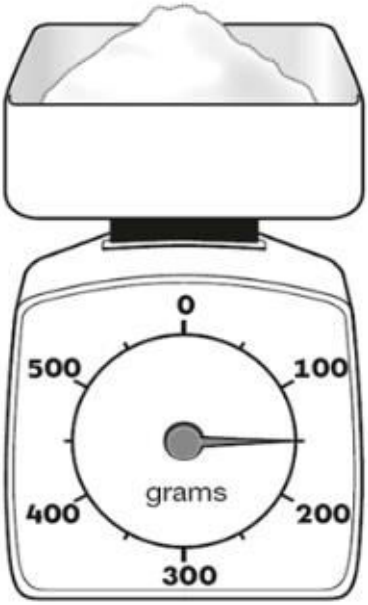

24 How much does the sugar weigh?

g

1 mark

KS1 – 2018 Paper – Reasoning

6.

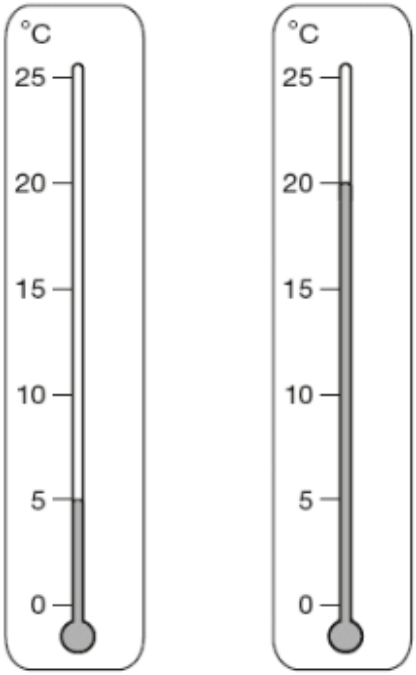

27 Look at the thermometers.

playground **classroom**

The temperature on the playground is lower than the temperature in the classroom.

How much lower?

°C

1 mark